DNA Technology Practice

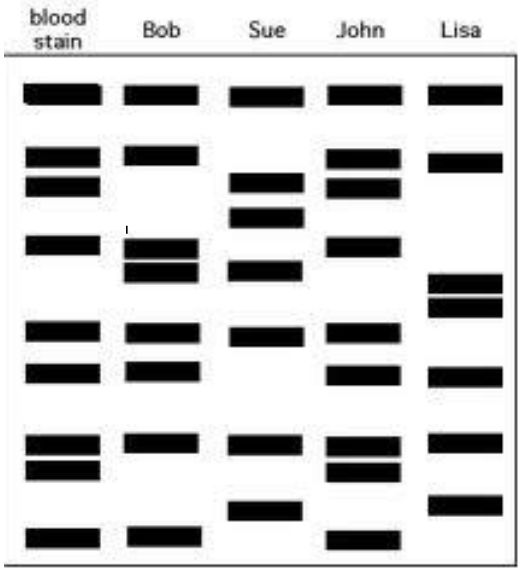

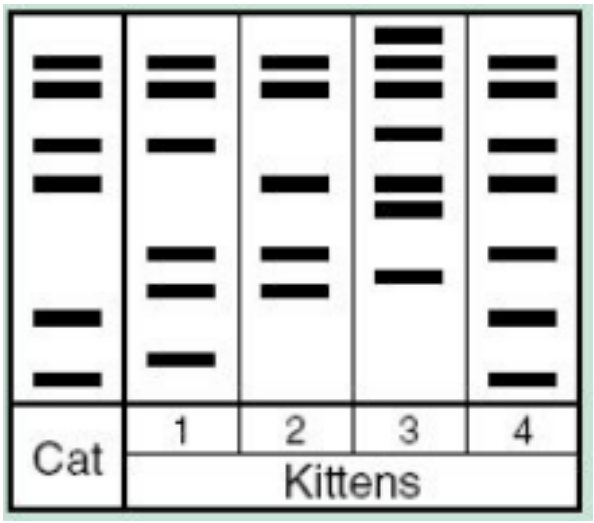

Blood from a suspect was left at a crime scene. Whose DNA matches the blood from the crime scene?

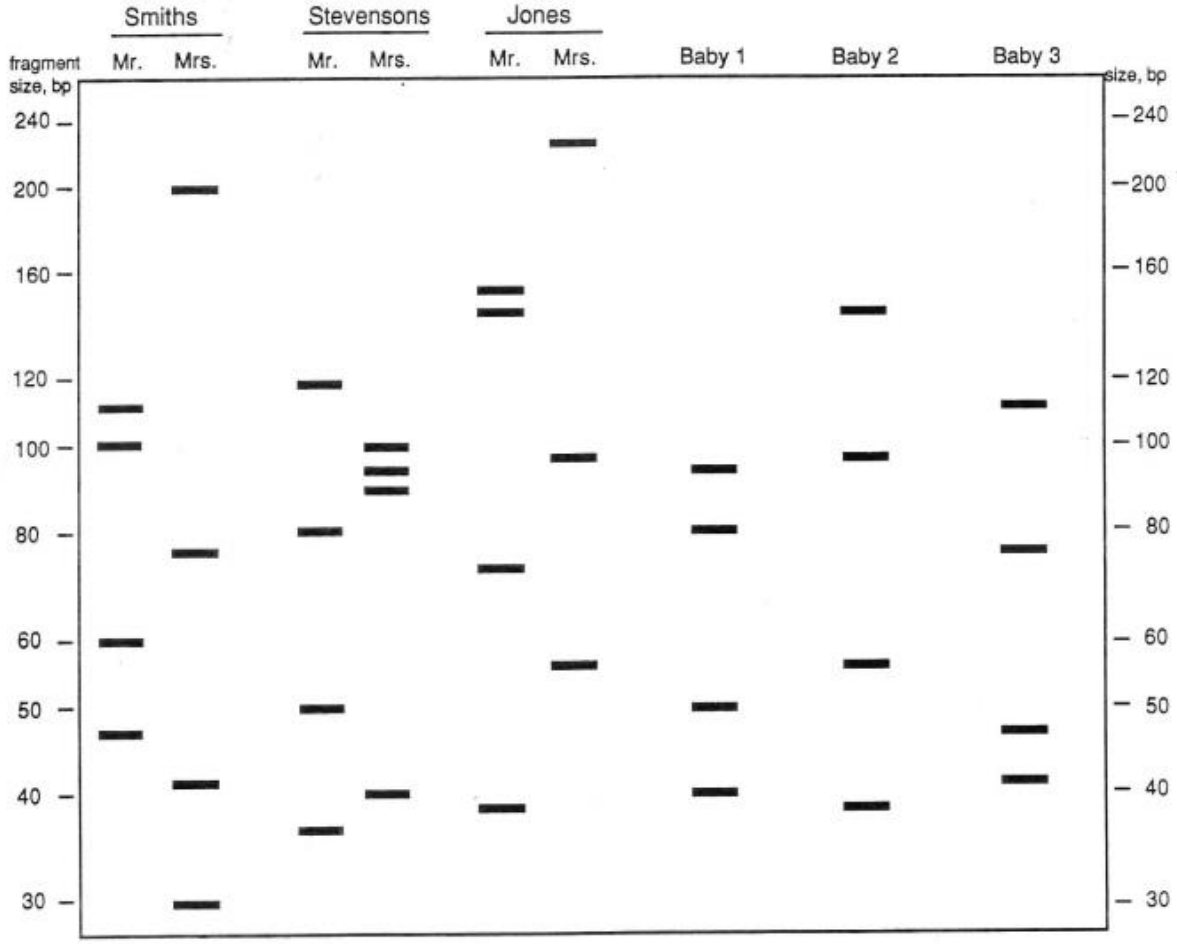

Which kitten most likely belongs to the cat according to the DNA evidence?

Match the babies with their parents:

Glue DNA Technology Practice Header Down Here

Engineering Insulin